Η γειτονιά της G

Ασκήσεις

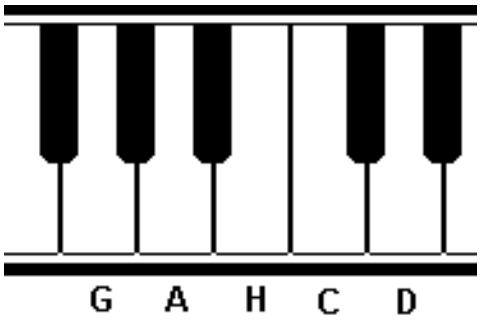

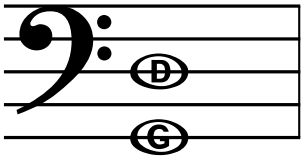

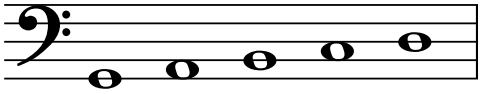

G A H c d

Γράψε μέσα στο τετραγωνάκι το όνομα της νότας:

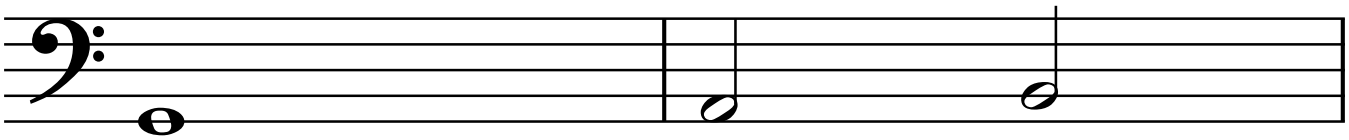

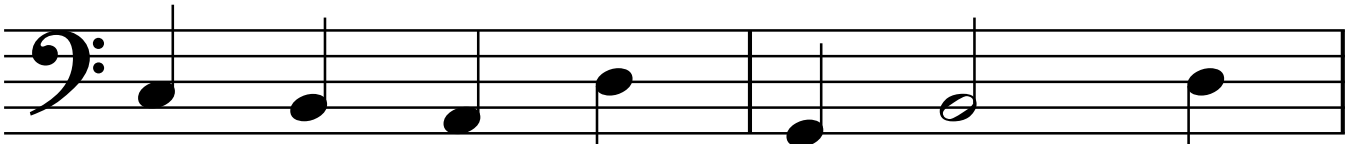

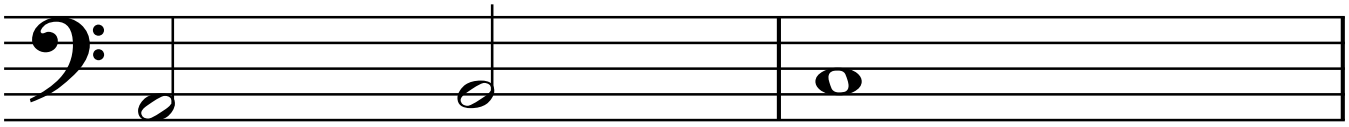

© Dimitris Theologitis 2020

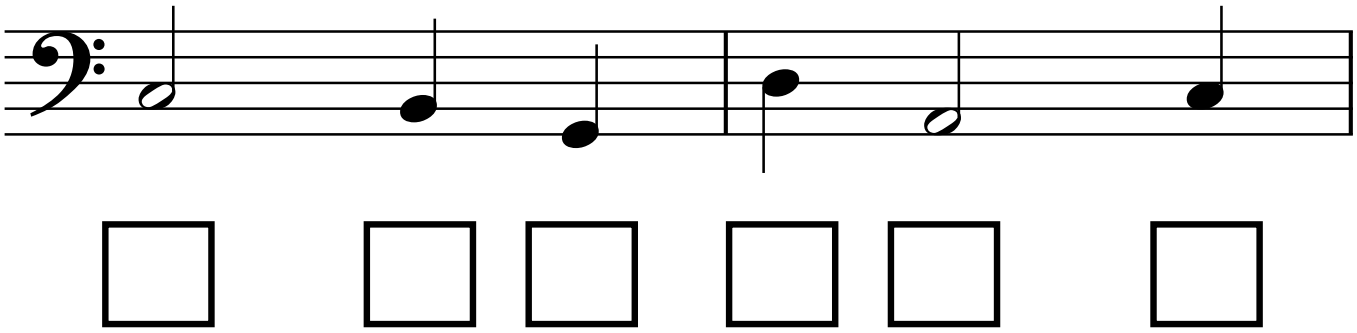

Διάβασε το όνομα της νότας και ζωγραφισέ την στο πεντάγραμμο :

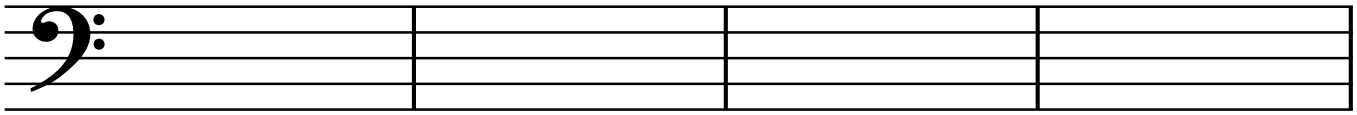

G A d H

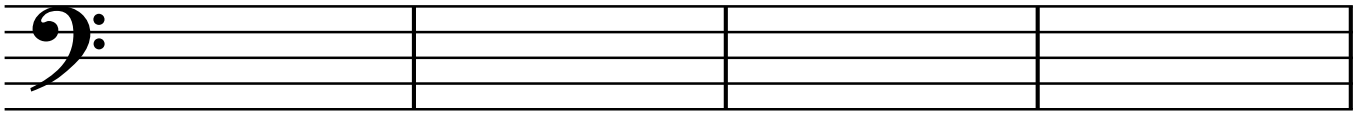

c d A H

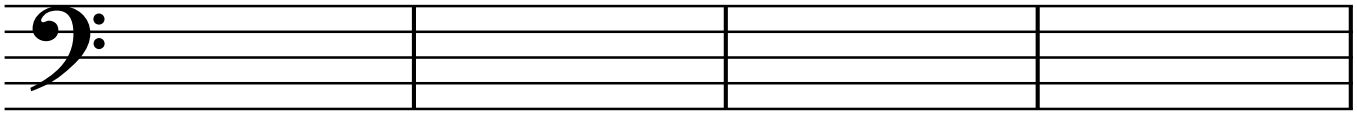

G A d A

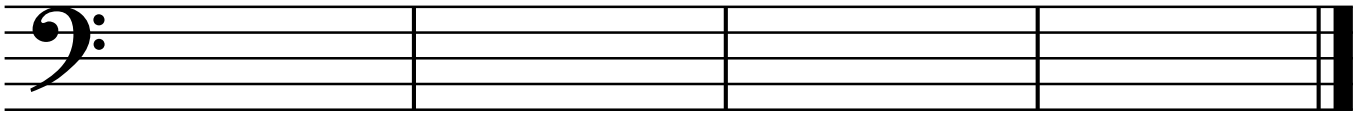

G H A c

© Dimitris Theologitis 2020